Yajilin

Rule
Blacken some white cells and then draw a single closed loop (without intersections or crossings) through all remaining white cells. Blackened cells cannot share an edge with each other. Some cells are outlined and in gray and cannot be part of the loop. Numbered arrows in such cells indicate the total number of blackened cells that exist in that direction in the grid.

Answer Key format: For each marked row/column, enter the length of the longest loop segment.

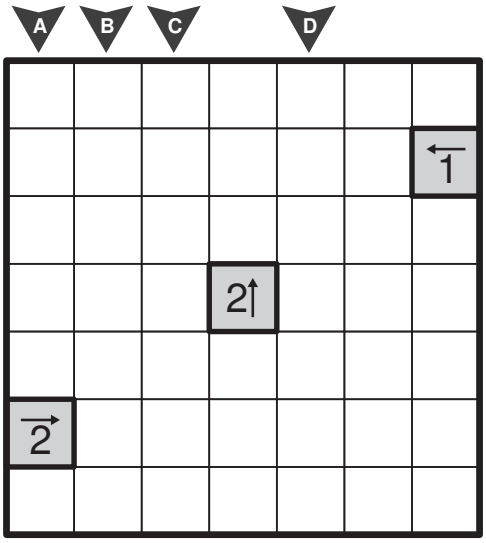

1

Introduction
2 points

2

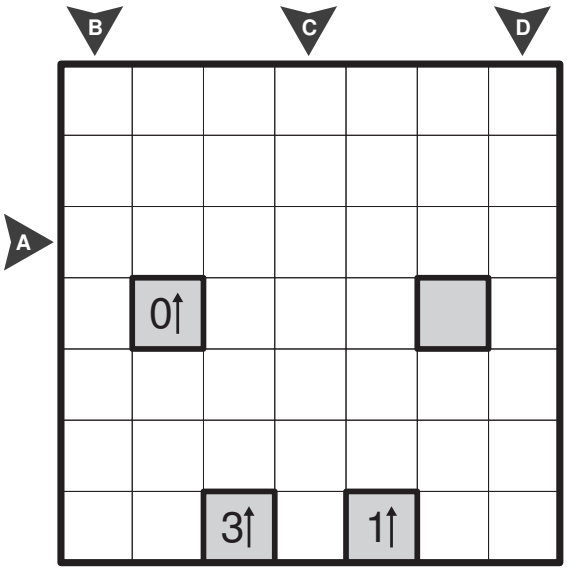

Introduction
2 points

LMI Beginners' Puzzle Contest
August 2014
Puzzles by Prasanna Seshadri

Yajilin

Rule
Blacken some white cells and then draw a single closed loop (without intersections or crossings) through all remaining white cells. Blackened cells cannot share an edge with each other. Some cells are outlined and in gray and cannot be part of the loop. Numbered arrows in such cells indicate the total number of blackened cells that exist in that direction in the grid.

Answer Key format: For each marked row/column, enter the length of the longest loop segment.

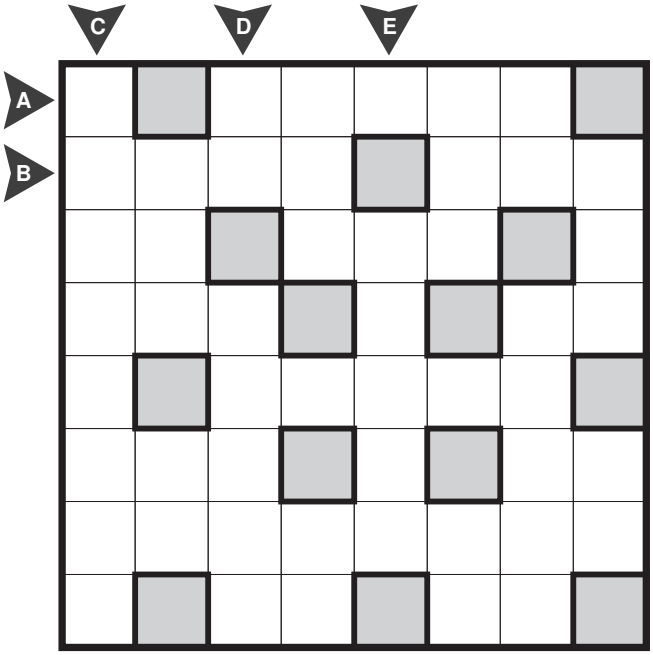

3

Intermediate
4 points

4

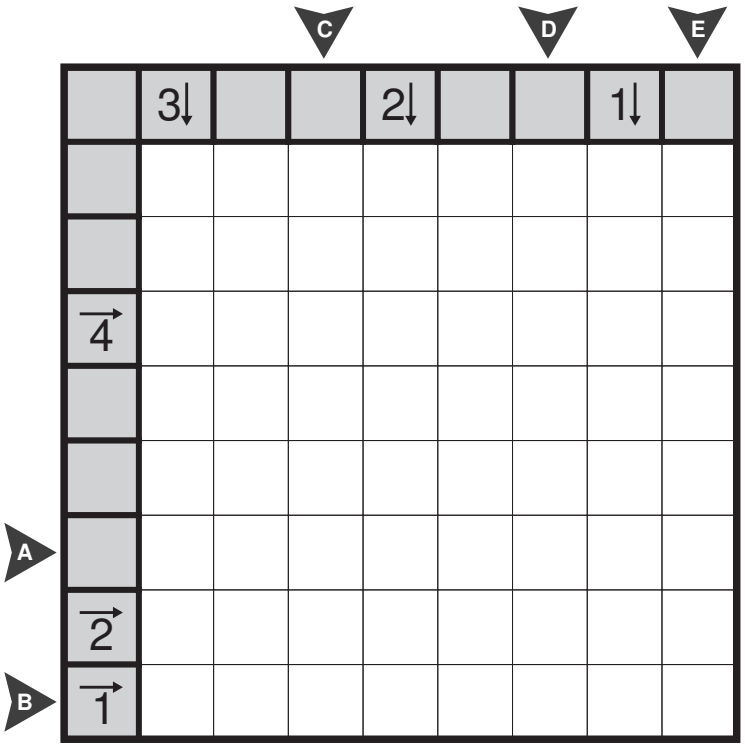

Intermediate
5 points

LMI Beginners' Puzzle Contest
August 2014
Puzzles by Prasanna Seshadri

Yajilin

Rule
Blacken some white cells and then draw a single closed loop (without intersections or crossings) through all remaining white cells. Blackened cells cannot share an edge with each other. Some cells are outlined and in gray and cannot be part of the loop. Numbered arrows in such cells indicate the total number of blackened cells that exist in that direction in the grid.

Answer Key format: For each marked row/column, enter the length of the longest loop segment.

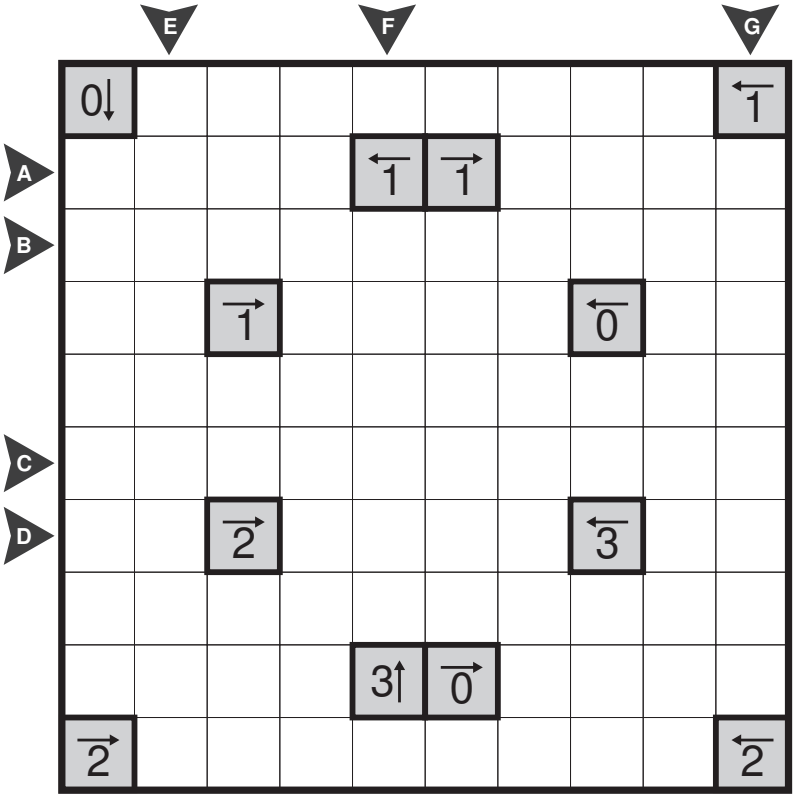

5

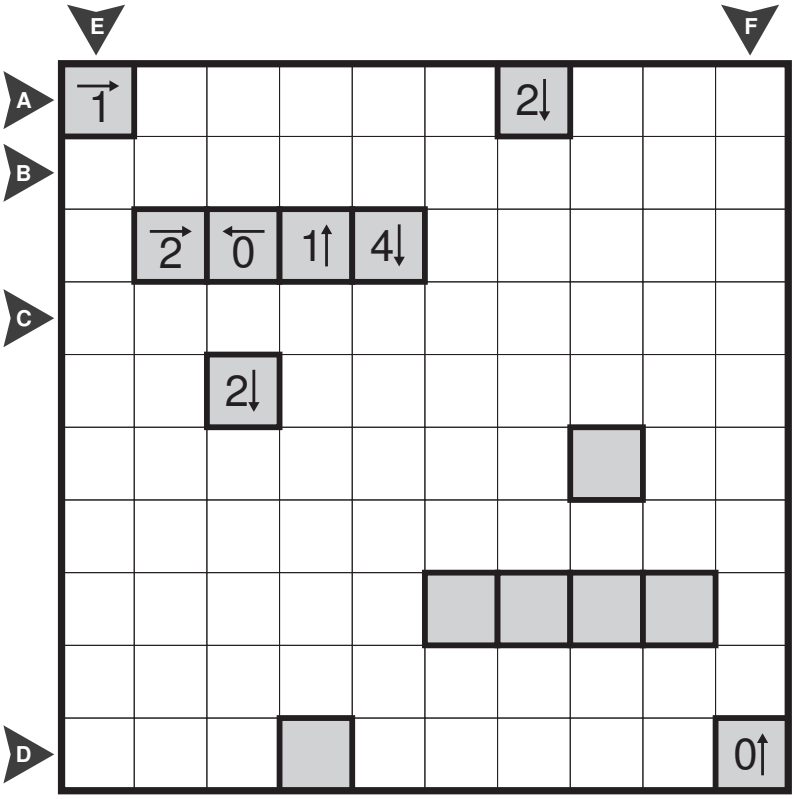

Challenging
11 points

6

Challenging
9 points

LMI Beginners' Puzzle Contest
August 2014
Puzzles by Prasanna Seshadri

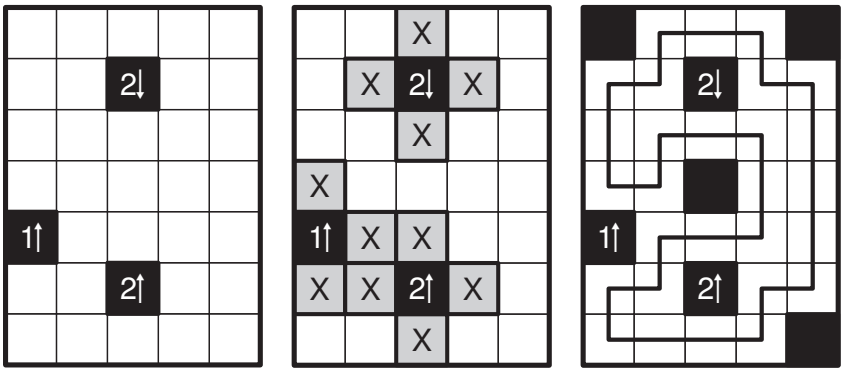

Solved Example for Exploratory puzzles

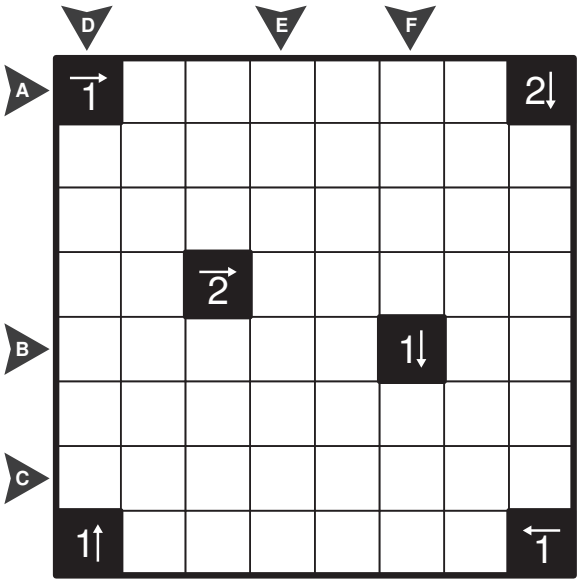

Answer Key format: For each marked row/column, enter the length of the longest loop segment.

7

Exploratory
3 points

8

Exploratory
14 points

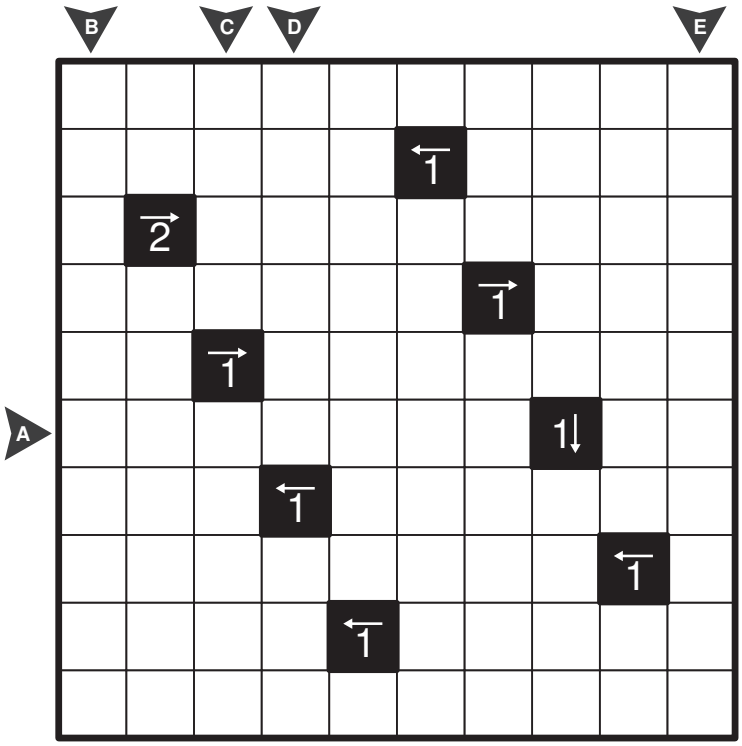

LMI Beginners' Puzzle Contest
August 2014
Puzzles by Prasanna Seshadri

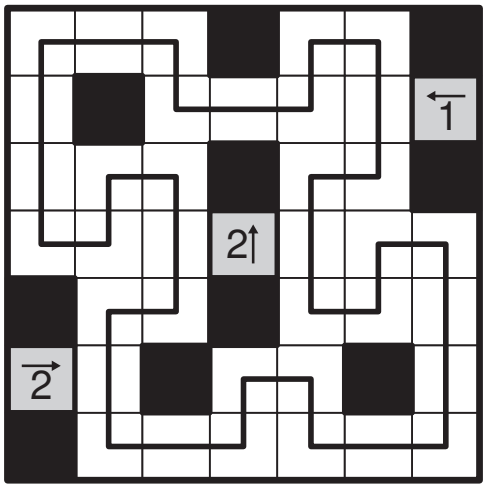

Yajilin

Rule
Blacken some white cells and then draw a single closed loop (without intersections or crossings) through all remaining white cells. Blackened cells cannot share an edge with each other. Some cells are outlined and in gray and cannot be part of the loop. Numbered arrows in such cells indicate the total number of blackened cells that exist in that direction in the grid.

Answer Key format: For each marked row/column, enter the length of the longest loop segment.

1

Introduction
2 points

2

Introduction
2 points

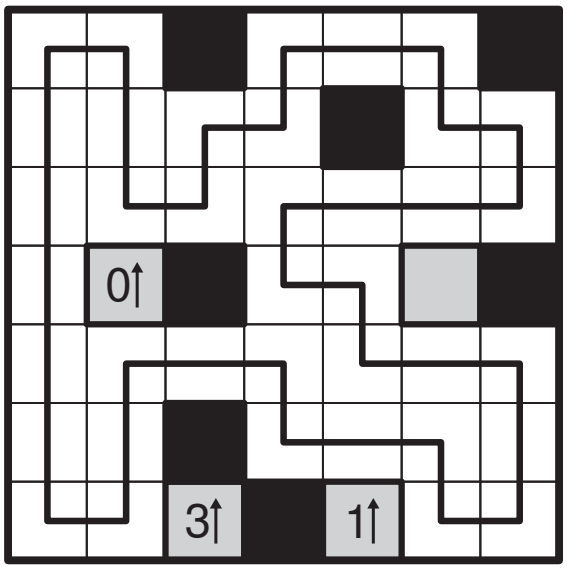

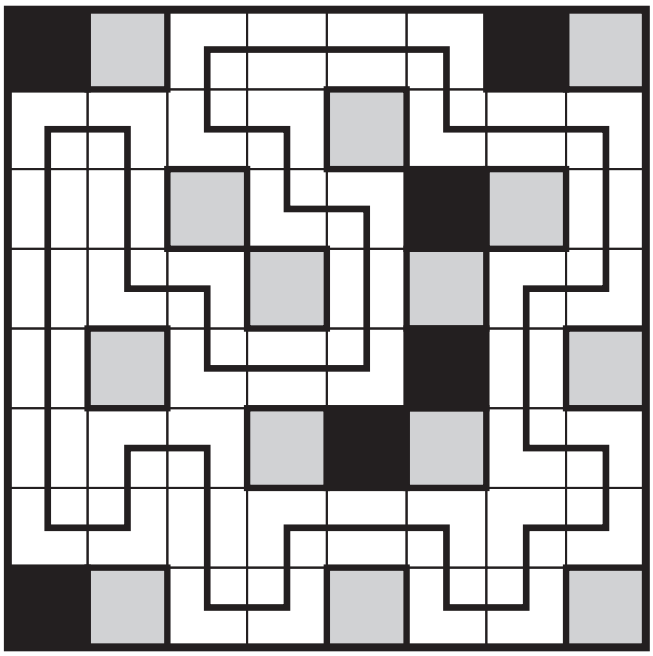

Yajilin

Rule
Blacken some white cells and then draw a single closed loop (without intersections or crossings) through all remaining white cells. Blackened cells cannot share an edge with each other. Some cells are outlined and in gray and cannot be part of the loop. Numbered arrows in such cells indicate the total number of blackened cells that exist in that direction in the grid.

Answer Key format: For each marked row/column, enter the length of the longest loop segment.

3

Intermediate
4 points

4

Intermediate

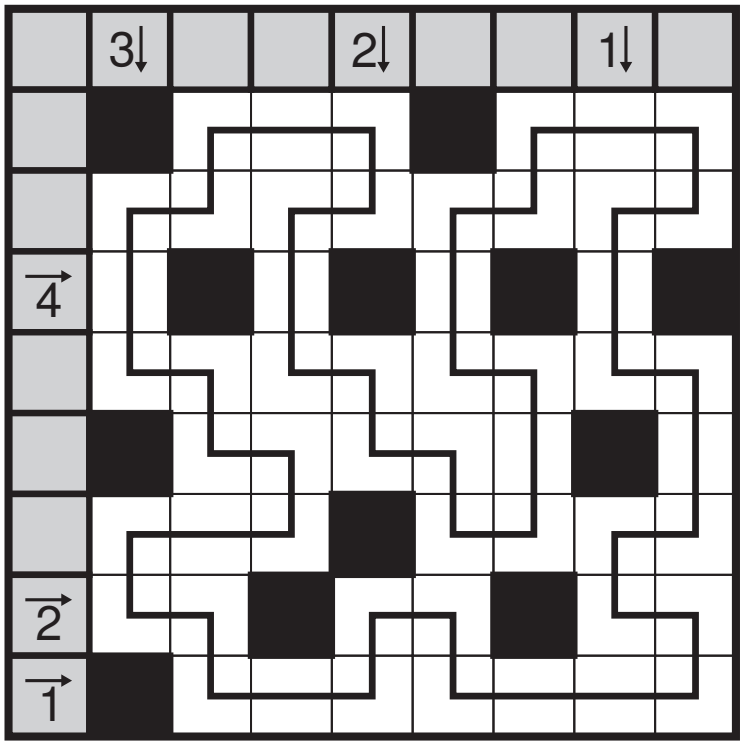

5 points

LMI Beginners' Puzzle Contest
August 2014
Puzzles by Prasanna Seshadri

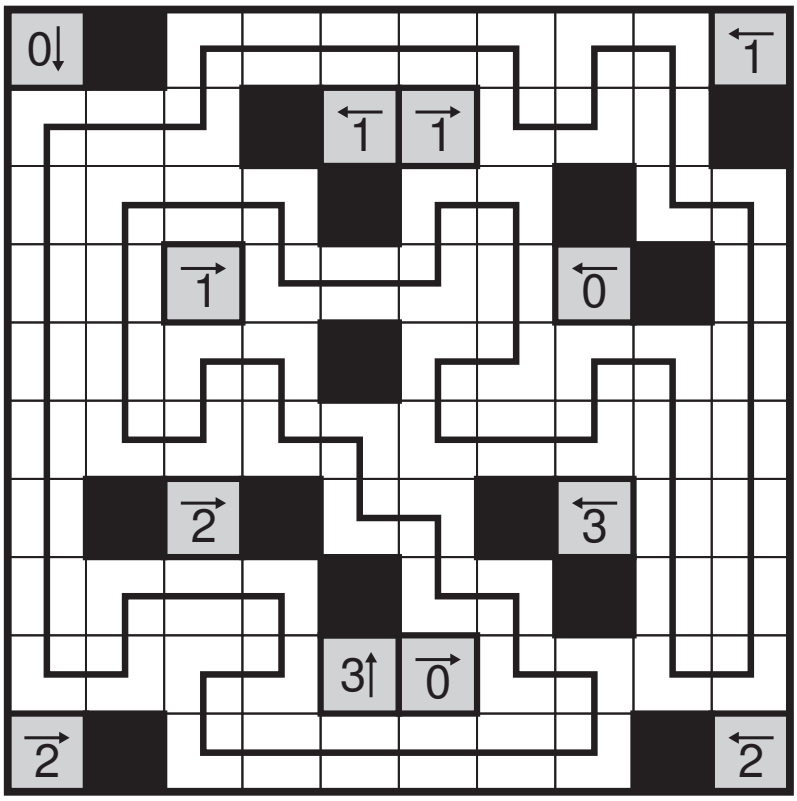

Yajilin

Rule
Blacken some white cells and then draw a single closed loop (without intersections or crossings) through all remaining white cells. Blackened cells cannot share an edge with each other. Some cells are outlined and in gray and cannot be part of the loop. Numbered arrows in such cells indicate the total number of blackened cells that exist in that direction in the grid.

Answer Key format: For each marked row/column, enter the length of the longest loop segment.

5

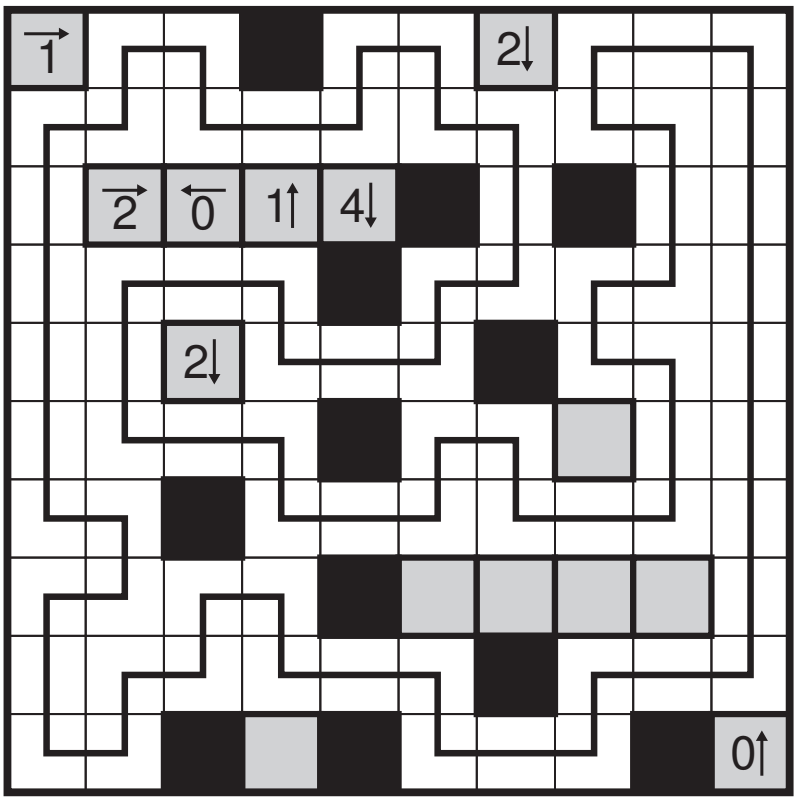

Challenging
11 points

6

Challenging
9 points

LMI Beginners' Puzzle Contest
August 2014
Puzzles by Prasanna Seshadri

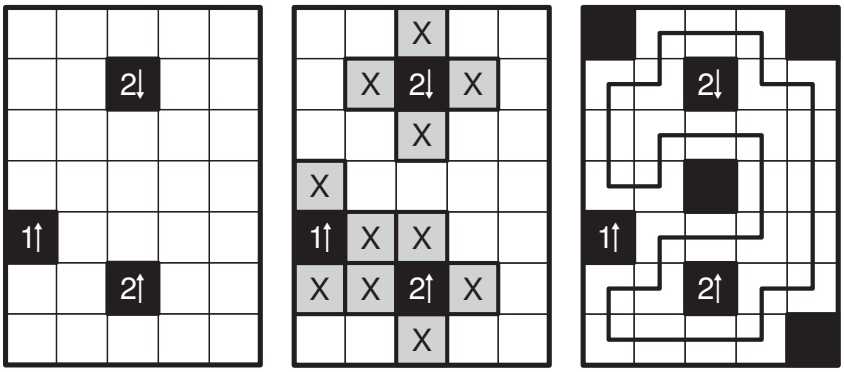

Solved Example for Exploratory puzzles

Answer Key format: For each marked row/column, enter the length of the longest loop segment.

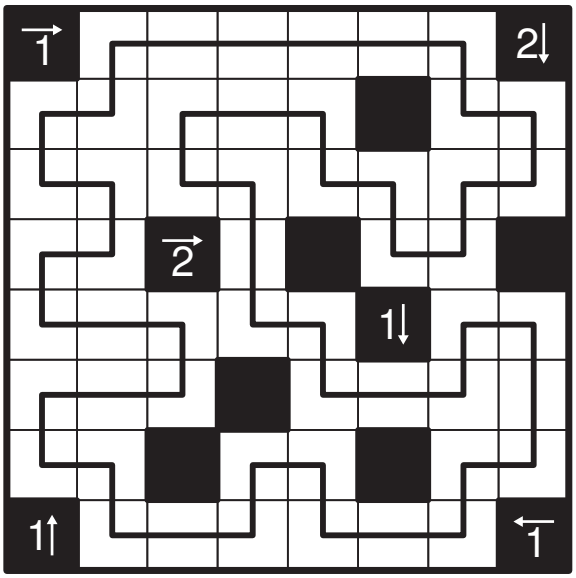

7

Exploratory
3 points

8

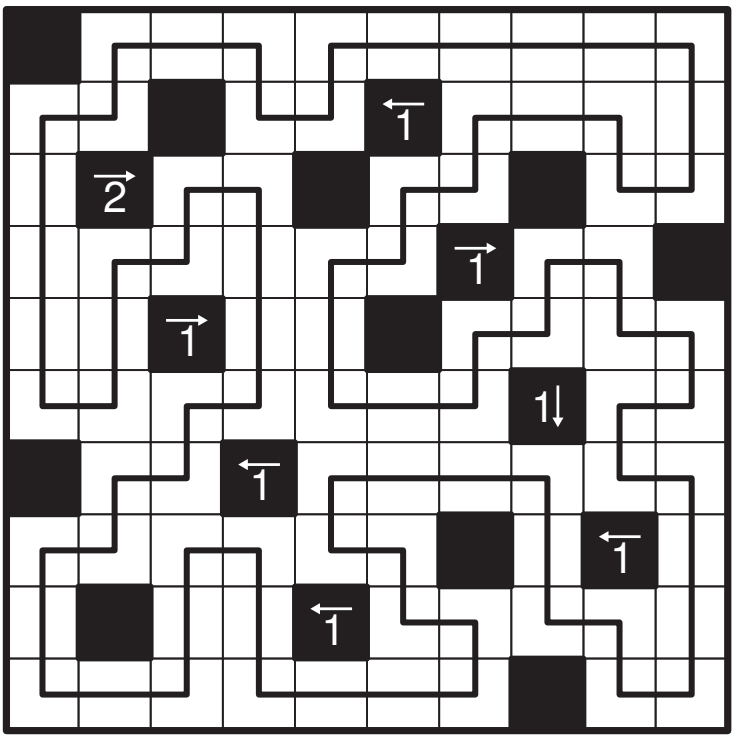

Exploratory
14 points

LMI Beginners' Puzzle Contest
August 2014
Puzzles by Prasanna Seshadri