# Indian Puzzle Championship 2011

# Online Practice Test - IB

http://logicmastersindia.com/IPC2011/pot.asp

*Points Table*

| | | |
|---|---|---|
| 1 | Kakuro | 30 |
| 2 | Fence | 15 |
| 3 | Hitori | 15 |
| 4 | Mastermind | 5 |
| 5 | Minesweeper | 20 |
| 6 | Paint By Number | 25 |
| 7 | Thermometer | 10 |
| 8 | Word Search | 30 |
| 9 | Group Sum Sudoku | 25 |
| 10 | Weights | 25 |
| 11 | Tents | 5 |
| 12 | Battleships | 20 |
| 13 | Simple Loop Finder | 20 |
| 14 | Magnets | 30 |
| 15 | Water Fun | 10 |
| | **Total** | **285** |

*19-Dec-2010 14:00 IST*

*60 minutes*

*Points are generally indicative of the difficulty of the puzzle and time required to solve it. However, your personal experience and preference might differ.*

## *Answer Keys*

There is no provision to solve the puzzle online. Each puzzle has one answer key. After solving the puzzle on paper, you have to enter the answer key in the submission site.

Answers keys for each puzzle is explained in the next page.

*Kakuro*
Enter the digits of top-left to bottom-right diagonal.

*Fence*
Starting from the top row, enter the number of cells ‘outside the loop’ in each row.

*Hitori*
Starting from the top row, enter the number of ‘shaded cells’ in each row.

*Mastermind*
Enter the number

*Minesweeper*
Starting from the top row, enter the number of mines in each row.

*Paint-by-Number*
Describe the top-left to bottom-right diagonal, 1 for black cell, 0 for white cell.

*Thermometer*
Describe the top-left to bottom-right diagonal, 1 if filled with mercury, 0 if not.

*Word-Search*
Enter the missing words, sorted alphabetically, and separated by comma

*Group Sum Sudoku*
Enter the digits of top-left to bottom-right diagonal.

*Weights*
Enter the digits in the pans from left to right top to bottom

*Tents*
Enter the number of tents attached horizontally to trees.

*Battleships*
Describe the top-left to bottom-right diagonal, 1 if battleship, 0 if no battleship.

*Simple Loop Finder*
Starting from the top row, enter the number of cells ‘outside the loop’ in each row.

*Magnets*
Describe the top-left to bottom-right diagonal, 1 if magnet, 0 if no magnet.

*Water Fun*
Describe the top-left to bottom-right diagonal, 1 if water, 0 if no water.

## *Kakuro*

Place one digit from 1 to 9 in each empty square so that the sum of the digits in each set of consecutive white squares (horizontal or vertical) is the number appearing to the left of a set or above the set. No number may appear more than once in any set of consecutive white squares.

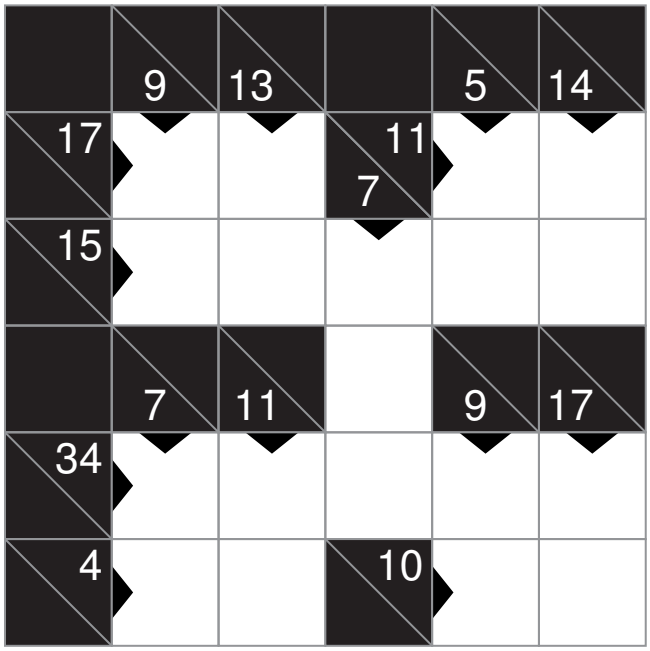


EXAMPLE

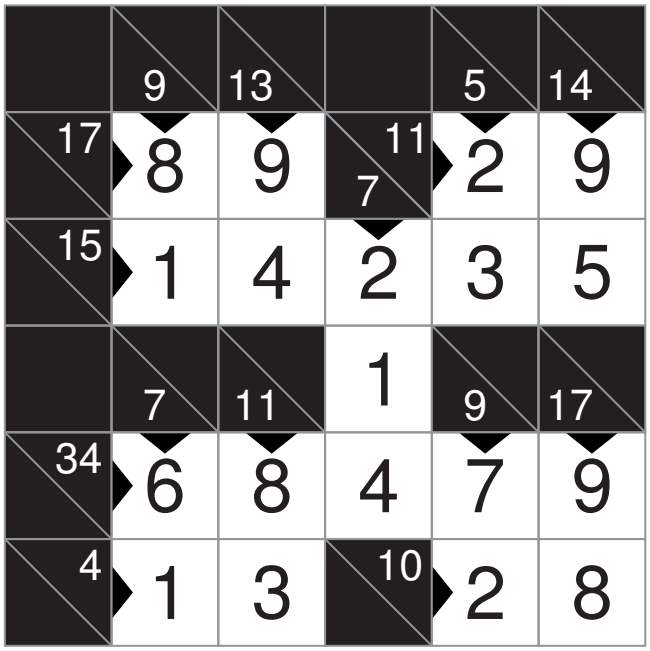


Answer Key: Enter the digits of top-left to bottom-right diagonal. (e.g. 84178)

## *Fence*

Draw a single continuous loop along the dotted vertical or horizontal line segments. Crossovers or branches are not allowed. Digits given inside the cell indicate the count of line segments surrounding that cell.

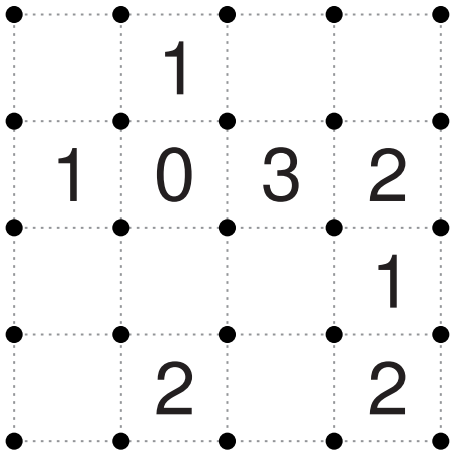


EXAMPLE

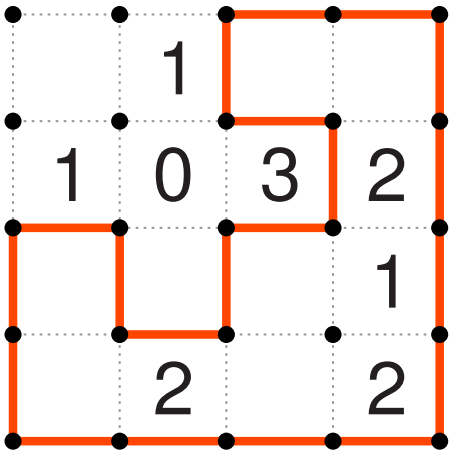


Answer Key: Starting from the top row, enter the number of cells ‘outside the loop’ in each row (e.g. 2310)

## *Hitori*

Black out some of the digits in the grid so that each row and each column contains distinct digits. Black cells must not touch each other horizontally or vertically. It must be possible to visit any white cell from another white cell using horizontal or vertical paths.

| | | | | |
|---|---|---|---|---|
| 4 | 5 | 9 | 3 | 2 |
| 1 | 9 | 9 | 2 | 2 |
| 7 | 2 | 9 | 1 | 4 |
| 7 | 3 | 2 | 5 | 3 |
| 2 | 1 | 5 | 4 | 5 |

EXAMPLE

| | | | | |
|---|---|---|---|---|
| 4 | 5 | 9 | 3 | 2 |
| 1 | 9 | 9 | 2 | 2 |
| 7 | 2 | 9 | 1 | 4 |
| 7 | 3 | 2 | 5 | 3 |
| 2 | 1 | 5 | 4 | 5 |

Answer Key: Starting from the top row, enter the number of ‘shaded cells’ in each row (e.g. 12121)

## *Mastermind*

Find out the correct series of numbers with the help of the information given by the black and white markers. Black markers indicate correct numbers in the right position, while the white ones mark correct numbers in the wrong place. Each number can occur only once in the solution and digit ‘0’ is not used.

9 8 1 3 ● ●

4 5 6 7 ○

2 8 9 5 ● ● ○

● ● ● ●

EXAMPLE

9 8 1 3 ● ●

4 5 6 7 ○

2 8 9 5 ● ● ○

2 8 5 3 ● ● ● ●

Answer Key: Enter the number (e.g. 2853)

## *Minesweeper*

Place the given number of mines into empty cells in the grid such that the numbers in the grid represent the number of mines in the neighboring cells, including diagonal ones.

| | | | | |
|---|---|---|---|---|
| | 3 | | | 1 |
| 1 | | | 3 | 1 |
| 1 | | | 4 | 2 |
| 1 | 2 | | | |
| 1 | | | | 2 |

EXAMPLE

| | | | | |
|---|---|---|---|---|
| | 3 | 💣 | 💣 | 1 |
| 1 | 💣 | 💣 | 3 | 1 |
| 1 | | | 4 | 2 |
| 1 | 2 | 💣 | 💣 | 💣 |
| 1 | 💣 | | | 2 |

Answer Key: Starting from the top row, enter the number of mines in each row (e.g. 22031)

## *Paint-By-Number*

Blacken some of the cells to find out the hidden figure. The numbers on the sides of the grid give the number of black cells in each black stretch in a certain row or column. The black regions are separated by one or more empty cells.

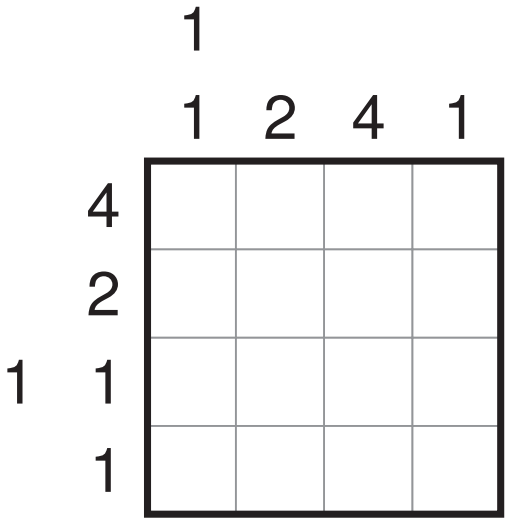


EXAMPLE

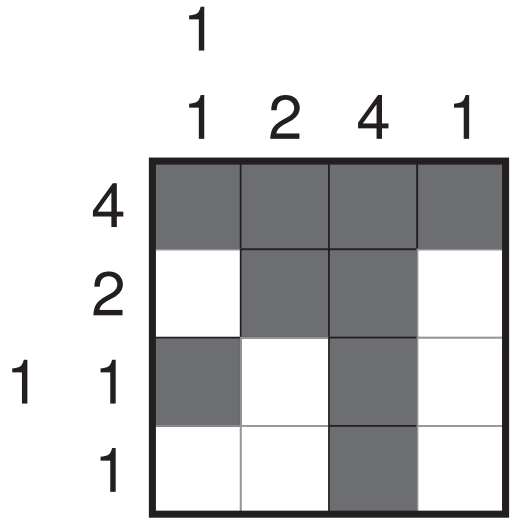


Answer Key: Describe the top-left to bottom-right diagonal, 1 for black cell, 0 for white cell (e.g. 1110)

## *Thermometer*

The thermometers in the grid all have their own level of mercury, which always flows from rounded end towards the other end. Thermometers may be empty, partially or completely full. Numbers around the grid indicate the numbers of cells in the corresponding row / column that contain mercury.

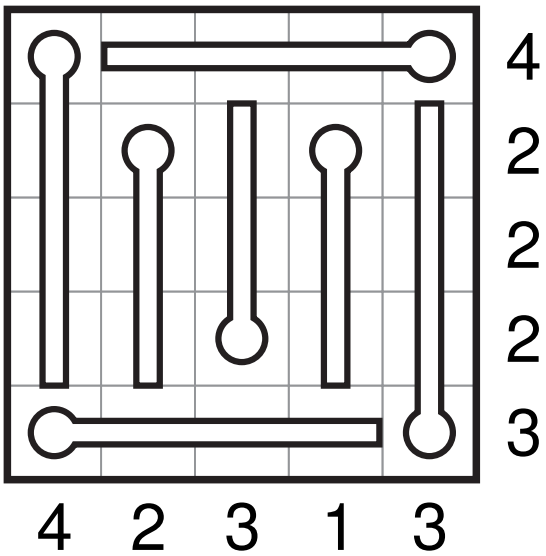


EXAMPLE

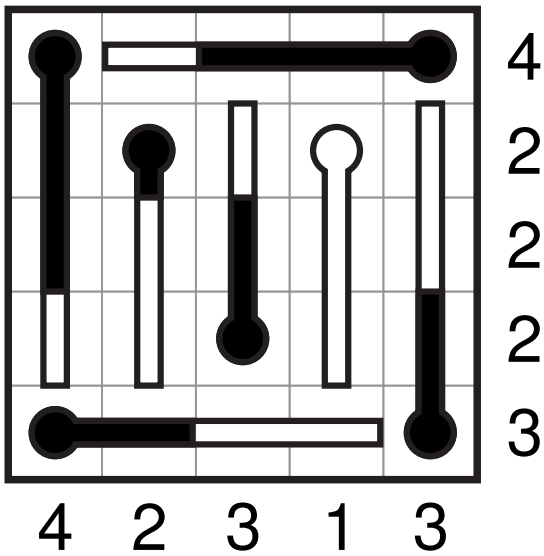


Describe the top-left to bottom-right diagonal, 1 if filled with mercury, 0 if not (e.g. 11101)

## *Word-Search*

5 of the 8 words in the list have been placed in the grid. Find the words in the list which have not been placed in the grid.

| | | | | | |
|---|---|---|---|---|---|
| S | H | V | J | R | M |
| T | A | I | G | I | A |
| N | S | S | E | R | S |
| E | H | T | R | A | Y |
| T | I | O | M | K | U |
| L | W | V | G | A | W |

AKARI
ARROW
HASHI
MASYU
SNAIL
SNAKE
TENTS
VISTA

EXAMPLE

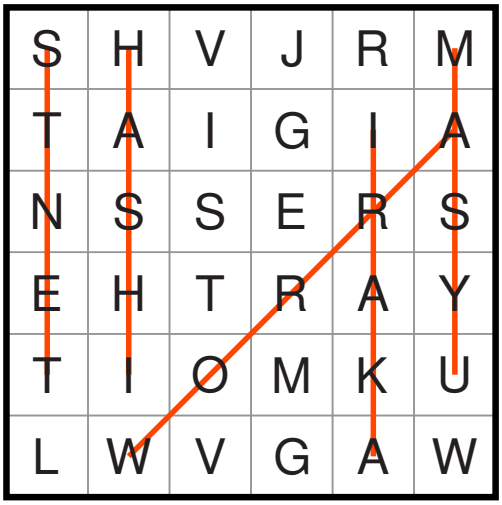


Missing Words
SNAIL
SNAKE
VISTA

Answer Key: Enter the missing words, sorted alphabetically, and separated by comma (e.g. SNAIL, SNAKE, VISTA)

## *Group Sum Sudoku*

Fill in the grid such that every row, every column and every 2x3 box contains the numbers 1 to 6. The number in the circle represents the sum of the digits surrounding it.

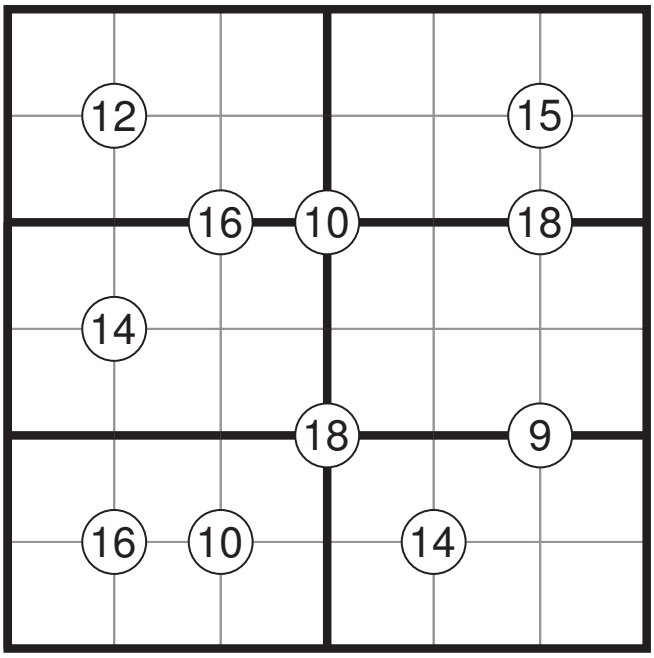


EXAMPLE

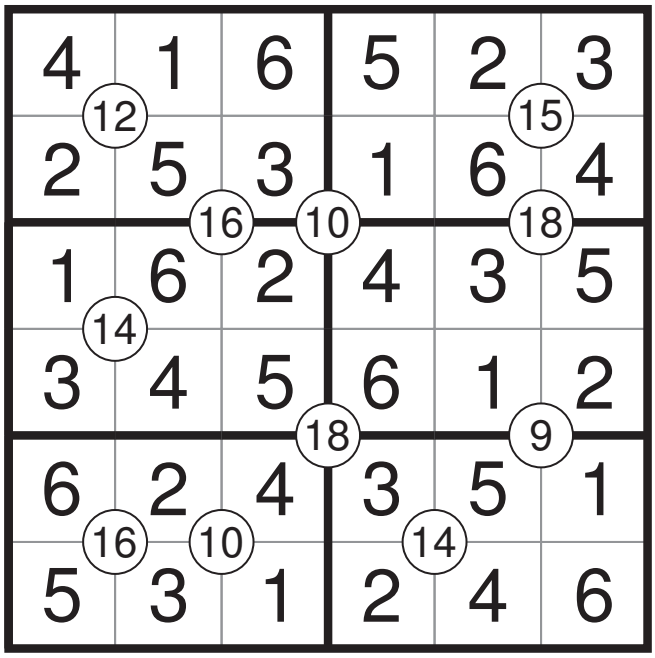


Answer Key: Enter the digits of top-left to bottom-right diagonal. (e.g. 452565)

## *Weights*

Assign digits from 1 to n to each weight, where n is the number of weights. The horizontal rod indicates that there is equal torque on both sides. The torque of each weight is its weight times its distance from fulcrum. Assume that the strings and rods have negligible weight.

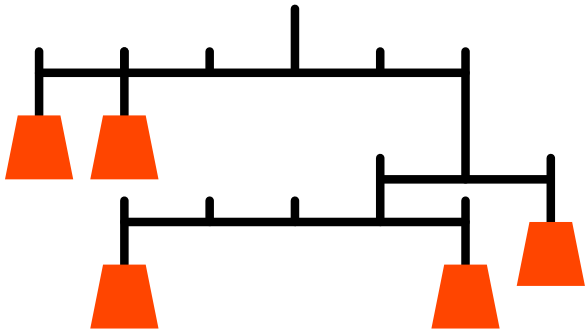

EXAMPLE

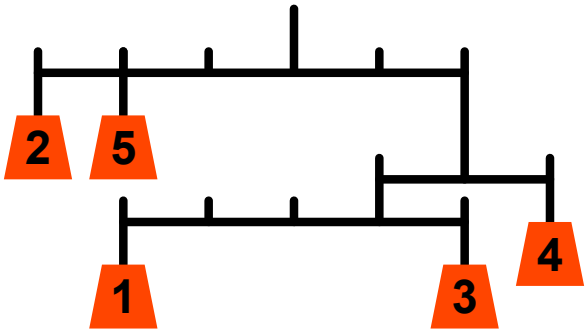


Answer Key : Enter the digits in the pans from left to right top to bottom (e.g. 25134)

## *Tents*

Place one tent horizontally or vertically next to each tree. Tents do not touch each other, not even diagonally. The numbers outside the grid indicate the number of tents in that row or column.

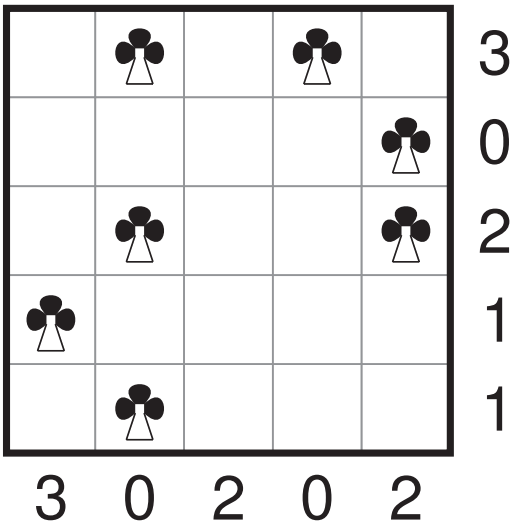


EXAMPLE

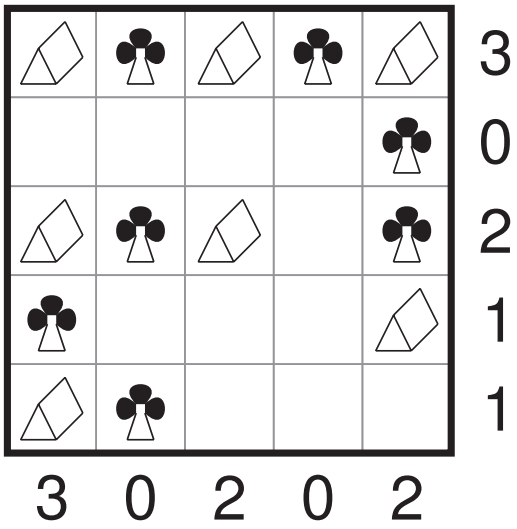


Answer Key: Enter the number of tents attached horizontally to trees. (e.g. 4)

## *Battleships*

Locate the position of the 10-ship fleet in the grid. The shapes of the ships are shown. There is one 4x1 battleship, two 3x1 cruisers, three 2x1 destroyers and four 1x1 submarines. The numbers beside the grid indicate the number of cells occupied by ships in each row, while the numbers below the grid indicate the number of occupied cells in each column. Ships cannot touch each other, not even diagonally. Some cells are known to be water and are indicated by waves.

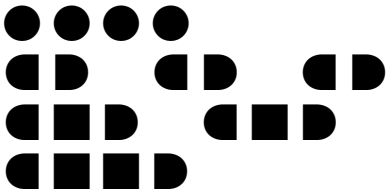

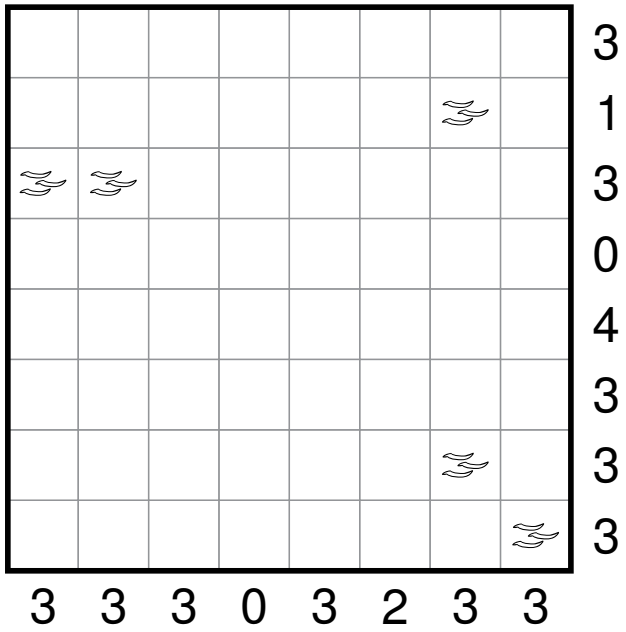


EXAMPLE

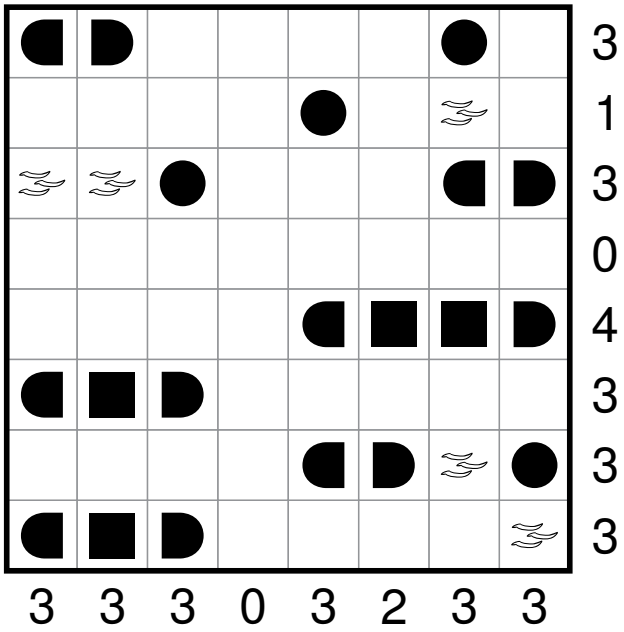


Answer Key: Describe the top-left to bottom-right diagonal, 1 if battleship, 0 if no battleship (e.g. 101010000)

## *Simple Loop Finder*

Draw a single continuous loop that visits all dots. The loop has only horizontal and vertical line segments. Some line segments are already drawn.

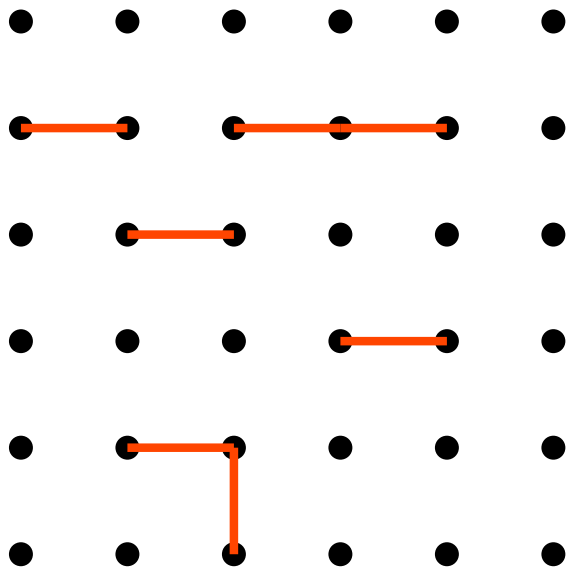

EXAMPLE

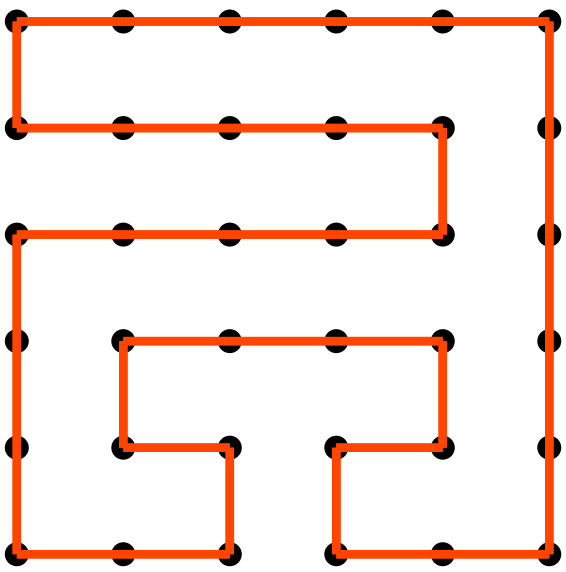

Answer Key: Starting from the top row, enter the number of cells 'outside the loop' in each row (e.g. 04031)

## *Magnets*

The grid is made up of magnetic and non-magnetic plates. Each magnetic plate has 2 halves: one positive (+) and one negative (-). Halves with the same polarity cannot touch each other vertically or horizontally. The digits outside the grid indicate the number of magnetic halves with a particular polarity in each row/column.

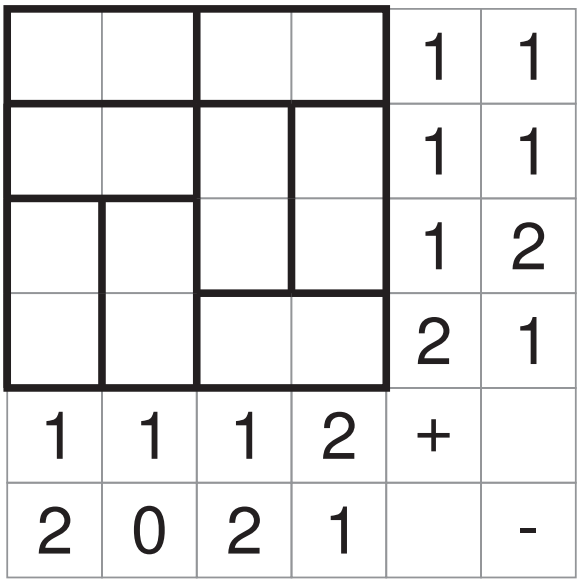


EXAMPLE

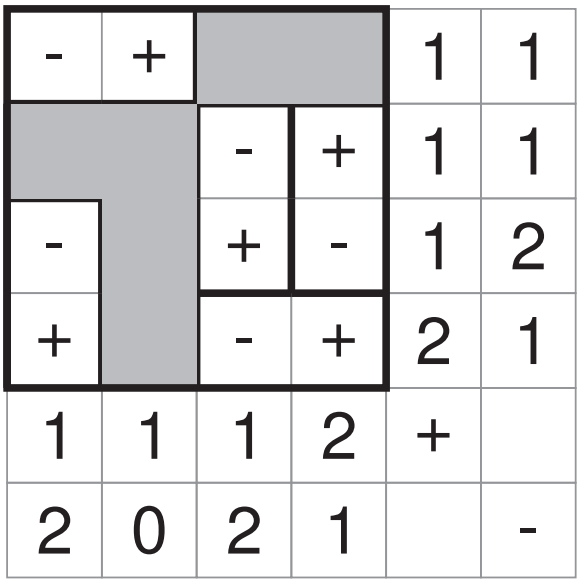


Answer Key: Describe the top-left to bottom-right diagonal, 1 if magnet, 0 if no magnet (e.g. 1011)

## *Water Fun*

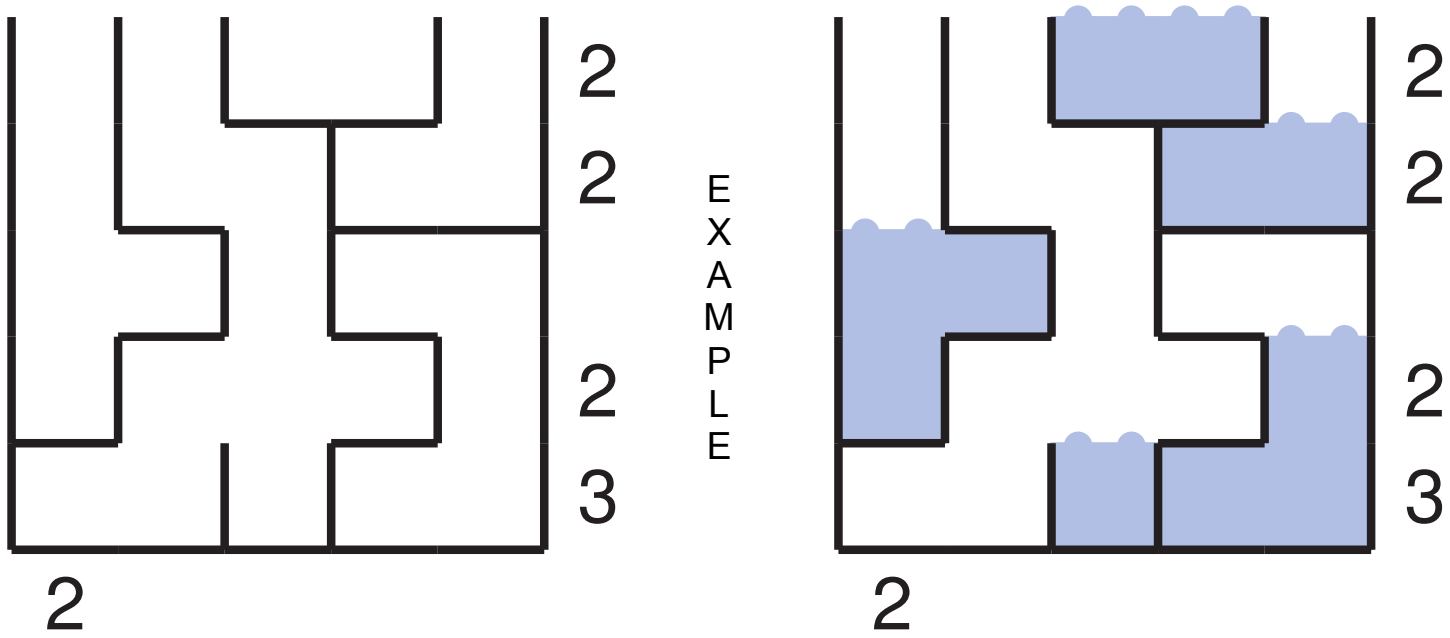

Fill water in some parts of the grid. The numbers below or next to the grid indicate how many squares of each row or column must be filled with water. Connected areas of filled cells must have same surface height everywhere – even if the surface is not connected, like in a U-shaped tube.

Answer Key: Describe the top-left to bottom-right diagonal, 1 if water, 0 if no water (e.g. 00001)

## *Notes about the Puzzles*

- The existing digits or letters can't be removed or erased.
- All the puzzles in this competition will have exactly one solution.
- Guess work is not needed to solve any puzzle in this competition. We strongly advise you not to guess any digit or letter.